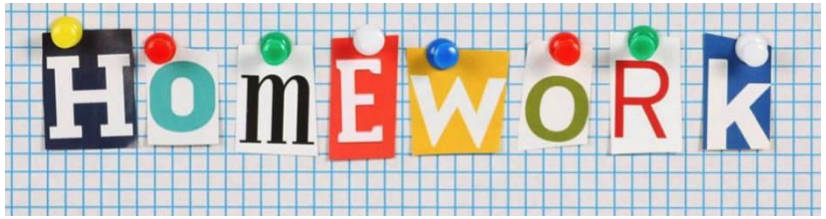

YEAR 4

Thursday 9th May

Homework Tasks (Year 4):

- **Maths:** Please complete and Mark the 'Money' tasks on the next pages of this document and record your responses in your homework jotter book.

Please place your homework books in the homework box by Wednesday 15th May

- **Spelling:** A spelling test, on **Summer Term 1 –Week 4 - blue words** will take place on **Thursday** (see the separate spelling sheet for this term – it is split into weeks and you will be instructed which week we are currently learning). Don't forget you have access to spelling shed to help you practice too!

- **Times Tables:** Please complete - and mark- Summer Term: Workout 4 p56-57 of your CGP 10-minute weekly workout book and your weekly test on the **5x, 8 x and 12x** table will be on **Friday**

- **Reading:** Please read for 45mins throughout the week.

Money

B

Name _____

1

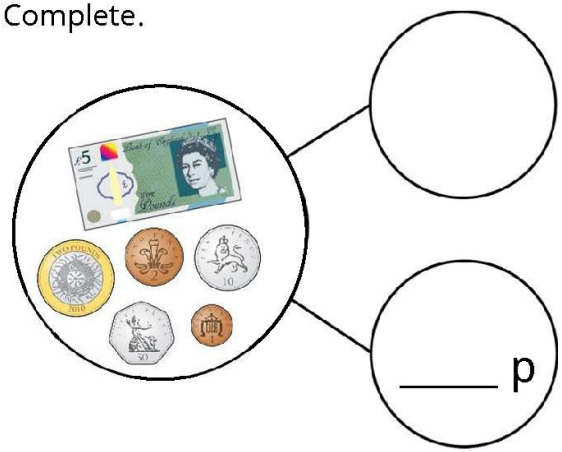

Complete.

£7 + _____ p = £_____

2 marks

2

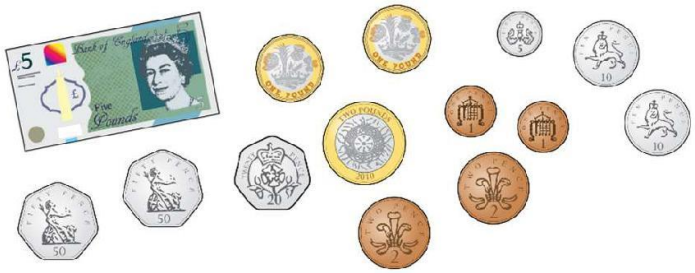

Circle the notes and coins which total £8.76

1 mark

3 Whitney has this money in her purse.

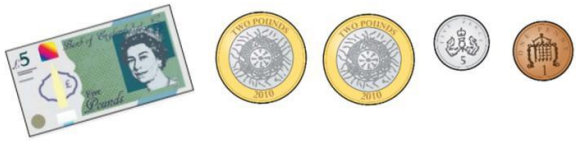

Circle the items she can buy.

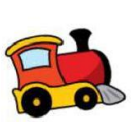

£9.99

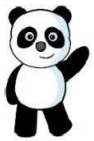

£9.05

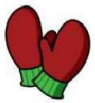

£8.89

1 mark

4

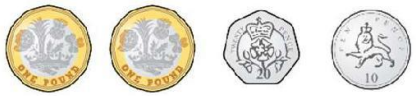

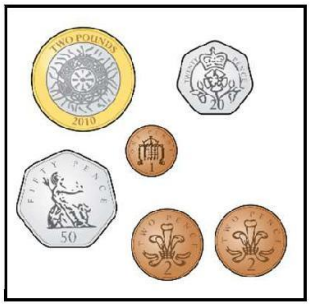

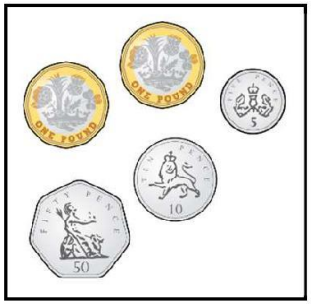

Draw an arrow to show where each coin will go to give each box the same total.

1 mark

White Rose Maths

5

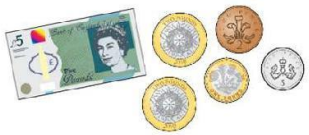

Use <, > or = to complete the comparisons.

£3.56 ◯ £3.50

£12.36 ◯ 12 pounds and 63p

Ten pounds and 7 pence ◯

3 marks

6 Here is a receipt.

Pasta.....£1.95
Tomatoes.....92p
Bread.....£2.15
Ice-cream.....£2.99

Circle the best **estimate** for the total cost.

£6 £7 £8 £9

2 marks

7 Dora has twelve pounds and fifty-five pence.

Alex has £11.45

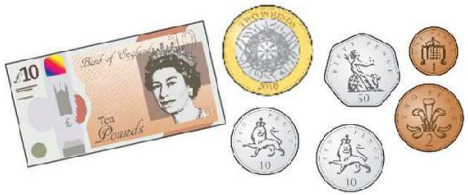

Tommy has

Order the children from least to most money.

_____ _____ _____

2 marks

How much more money does Tommy have than Dora?

_____

1 mark

8 Rosie empties her money box.

She has 8 fifty pence pieces.
She has 4 twenty pence pieces.
She has 3 pound coins.

How much does Rosie have altogether?

£ _____

2 marks