Homework Tasks (Year 5):

- **GPS:** Please read 'Pirates' on pg.2 of this file then answer – and mark – the 'Word' and 'Sentence' questions on pg.3 and 4. Answers can be found on pg.5. Please use these to help work out how to answer any questions you are unsure about. Your responses should be recorded in your Homework Jotter provided by school.
- **Maths:** Please complete – and mark – 'Calculating Angles Around a Point' on pg.6 of this file. Answers can be found on pg.7. Please use these to help work out how to answer any questions you are unsure about. Your responses should be recorded in your Homework Book provided by school.

Please ensure your completed homework is handed in at school on Wednesday 15th May

- **Spelling:** A spelling test on **Summer 1 Week 4** list of words will take place next **Friday**. The list of words is available separately on the Woodpecker Class page of the school website. Please log onto Spelling Shed to support practice at home.
- **Multiplication Facts:** A test of a variety of multiplication facts will take place every **Thursday**. Please practise all facts up to 12 x 12.
- **Reading:** You are expected to do **at least 20 minutes** of independent reading at home, **every day**. *Please remember to log all new books read – both those at home and at school – in our class reading log as there are no home reading records in Woodpecker Class*:

Pirates

"Ooh arr, Matey!" Everybody knows that pirates were the villains of the sea who roamed the ocean waves during the 17th and 18th centuries. But were they actually the merciless criminals that we've been led to believe?

In fact, many pirates were actually privateers. They were basically pirates with a license to commit crimes granted by governments. Francis Drake is one of the most famous admirals in British history and was a personal favourite of Queen Elizabeth I. Much of his time at sea was spent attacking and looting Spanish ships and pillaging and plundering their settlements around the world. Spain and many other countries considered him a pirate in the same way as we would Blackbeard and Captain Kidd, but to the British, he was a hero.

Pirates also had a strong code of honour, at least amongst themselves. They all had a vote in the running of the ship, rarely stole from each other, never gambled and were in bed early every night.

all resources ©2022 Literacy Shed

http://www.literacyshedplus.com

FOCUS ON - WORD

1 Write each of the underlined nouns in the correct column.

Many pirates were actually privateers, which meant that they were basically pirates with a licence to commit crimes granted by governments.

singular	plural

2 Remove the suffix and write the root word.

root word		suffixed word
_____	←	merciless
_____	←	famous
_____	←	countries

3 Tick one box in each row to show which prefix can be used in order to create new words.

word	prefix *im*	refix *re*	prefix *dis*
personal			
belief			
considered			
commit			

FOCUS ON · SENTENCE

1 Tick the sentence that contain a modal verb.

- ◯ Francis Drake is one of the most famous admirals in British history.
- ◯ He was a personal favourite of Queen Elizabeth I.
- ◯ Much of his time at sea was spent attacking and looting Spanish ships.
- ◯ Many countries considered him a pirate in the same way as we would Blackbeard.

2 Underline the relative clause in this sentence.

Everybody knows pirates were the villains of the sea who roamed the ocean waves.

3 Choose the correct adverb of possibility to complete the sentence below.

Tick **one**.

Everybody knows that pirates were the villains of the sea, but _____ they were not actually the criminals that we have been led to believe.

- ◯ happily
- ◯ maybe
- ◯ never
- ◯ also

4 Choose and write the correct pair of verbs so that the sentence makes grammatical sense.

_____ they criminals of the sea, or _____ they?

was/wasn't	**were/weren't**	**will/won't**

Answers - Pirates

WORD

1. singular noun = licence
   plural nouns = pirates, privateers, crimes, governments
2. mercy – merciless
   fame – famous
   country – countries
3. **im**personal
   disbelief
   reconsidered
   recommit

SENTENCE

1. 4th option – Many countries considered him a pirate in the same way as we would Blackbeard.
2. Everybody knows pirates were the villains of the sea **who roamed the ocean waves**.
3. 2nd option – maybe
4. **Were** they criminals of the sea, or **weren't** they?

Calculating Angles Around a Point

4. Draw lines to match up the correct degrees, number of right angles and turns.

360°	2 right angles	three quarter turn
180°	1 right angle	full turn
90°	3 right angles	half turn
270°	4 right angles	quarter turn

VF
HW/Ext

5.

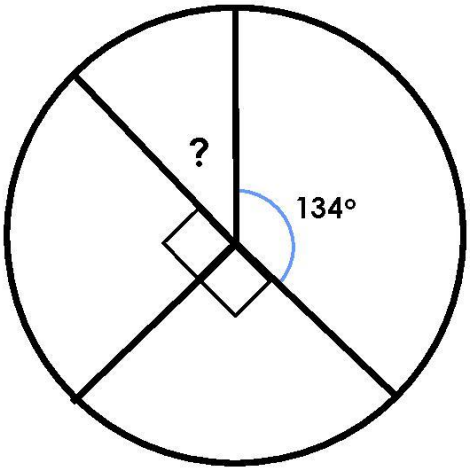

True or false? The missing angle is 51°.

VF
HW/Ext

6.

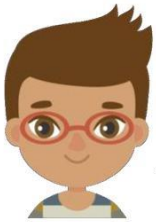

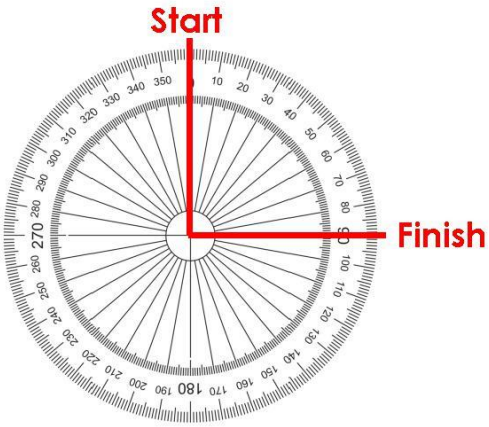

Jakub gives these instructions. What mistake has he made? Explain your answer.

From the start, if I make a quarter turn clockwise, then a 120° turn anti-clockwise, followed by a right-angled turn anti-clockwise and a 115° turn anti-clockwise I will reach the finish.

RPS
HW/Ext

© Classroom Secrets Limited 2019

Homework/Extension
Calculating Angles Around a Point

Expected

4. 90° – 1 right angle – quarter turn, 180° – 2 right angles – half turn, 270° – 3 right angles – three quarter turn, 360° – 4 right angles – full turn
5. False, the missing angle is 46°.
6. The final turn should be 160°, not 115°.

© Classroom Secrets Limited 2019